Clue 1: Perimeter of Rectilinear Shapes

Calculate the perimeter of each rectilinear shape. Remember to calculate the length of the sides that are missing!

The solution that occurs the most will reveal a clue about who finds the tennis kits.

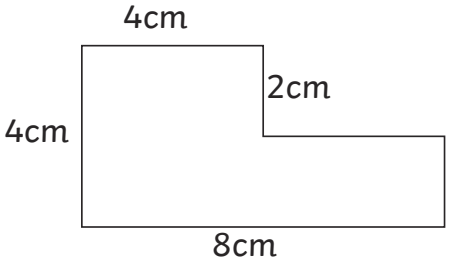

perimeter = **24cm**

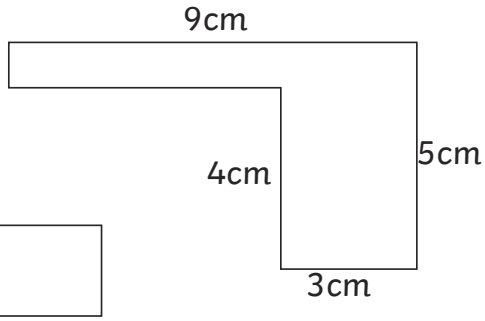

perimeter = **28cm**

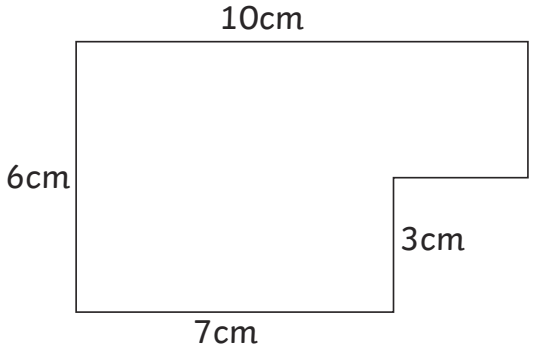

perimeter = **32cm**

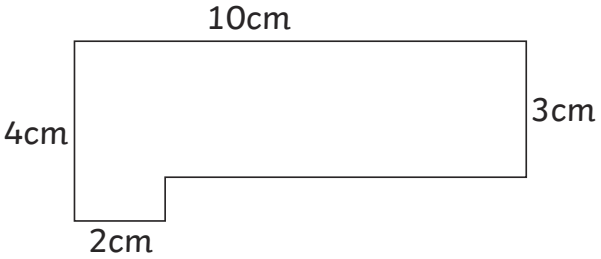

perimeter = **28cm**

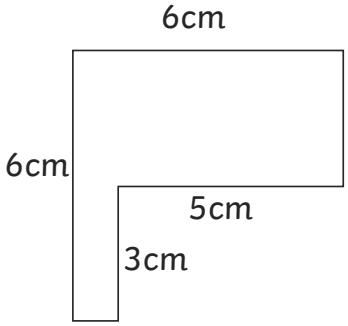

perimeter = **24cm**

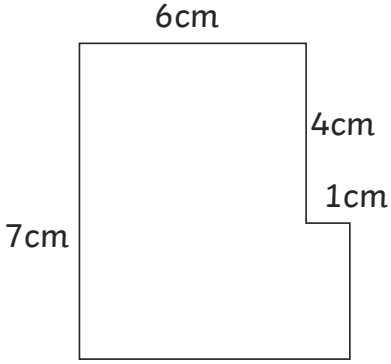

perimeter = **28cm**

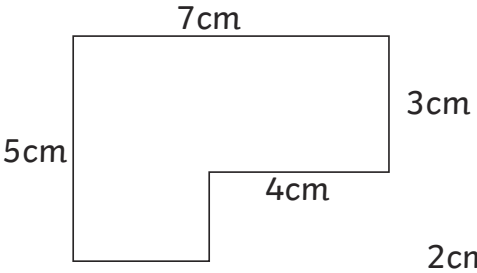

perimeter = **24cm**

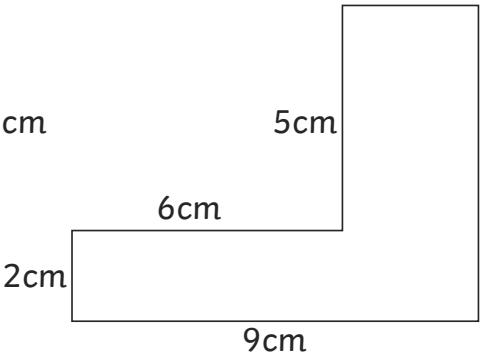

perimeter = **32cm**

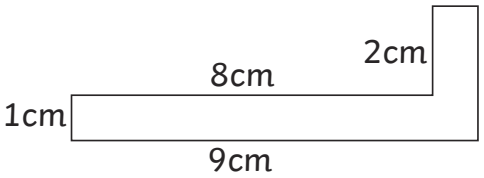

perimeter = **24cm**

24cm	**28cm**	**32cm**
The player doesn't come from South America.	The player doesn't come from North America.	The player doesn't come from Africa.

Clue: The player who finds the kits doesn't come from **South America**.

visit twinkl.com

Clue 2: Equivalent Measures

Find a path through the maze by following the correct equivalent measures. You can only move horizontally or vertically through the maze.

The path will reveal a clue about the special skill of the player who finds the kits.

Start	**1.09l = 1090ml**	**6.37km = 6370m**	**56g = 0.056kg**	12mm = 0.12cm
4.7kg = 4700g	**6mm = 0.6cm**	334ml = 3.34l	**509cm = 5.09m**	**578m = 0.578km**
2.09km = 2090m	12.6m = 126cm	**670mm = 0.67m**	0.7kg = 70g	**5.06l = 5060ml**
2.34m = 234mm	**45ml = 0.045l**	**930g = 0.93kg**	**1600m = 1.6km**	**45m = 4500cm**
25kg = 25 000g	**34cm = 340mm**	6.32km = 632m	**0.03m = 3cm**	6ml = 0.06l
250ml = $\frac{1}{4}$l	39cm = 0.39mm	**$\frac{3}{4}$m = 75cm**	1.75kg = 175g	**890m = 0.89km**
The player's special skill is not a serve or volley.	**The player's special skill is not a backhand or slice.**	**The player's special skill is not speed or a slice.**	**The player's special skill is not a volley or backhand.**	**The player's special skill is not speed or a serve.**

Clue: The special skill of the player who finds the kits is not a **serve or volley**.

visit twinkl.com

Clue 3: Measuring Angles

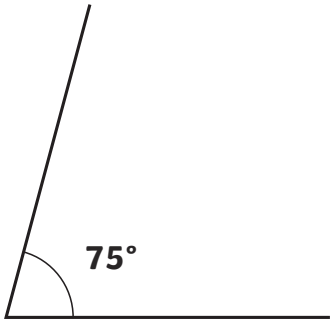

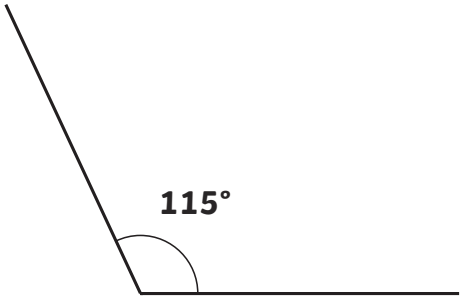

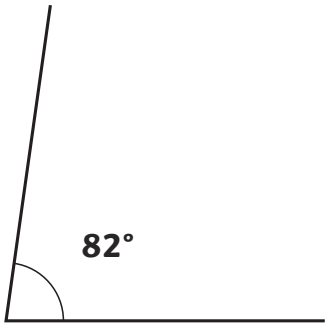

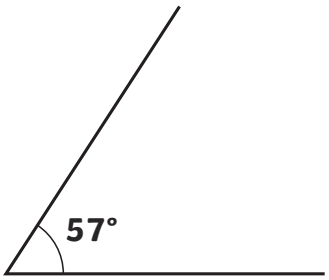

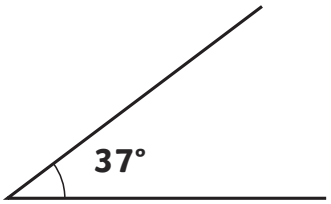

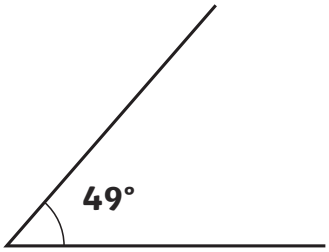

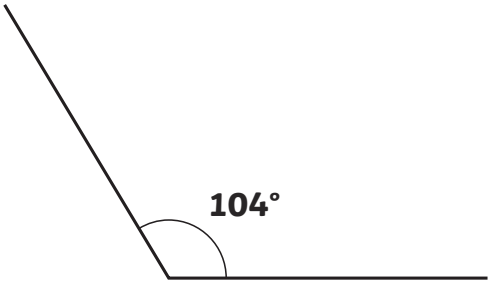

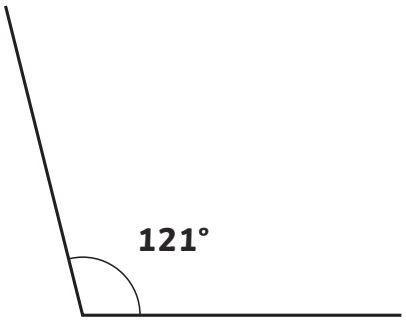

Measure each angle and match them to the correct answers.

The one remaining answer box will tell you a clue about the player who finds the kits.

121° The player's kit is blue or black.
49° The player's kit is green or black.
104° The player's kit is green or blue.
57° The player's kit is white or black.
75° The player's kit is green or purple.
64° The player's kit is blue or white.
82° The player's kit is purple or white.
115° The player's kit is black or purple.
37° The player's kit is white or green.

Clue: The player who finds the kits has a **blue** or **white** kit.

visit twinkl.com

Clue 4: Prime and Composite Numbers

Look at these maths statements and decide whether they are true or false. If it is true, put a tick. If it is false, put a cross.

Count the number of ticks and crosses.

If there are more ticks than crosses, the player who finds the kits is male.

If there are more crosses than ticks, the player who finds the kits is female.

	True ✓	**False ✗**
2 is a prime number.	✓	
23 is the only prime number between 20 and 30.		✗
15, 16 and 17 are all composite numbers.		✗
The next prime number after 50 is 53.	✓	
There are 3 prime numbers between 1 and 10.		✗
The prime numbers between 30 and 40 are 31 and 37.	✓	
67 is a composite number.		✗
The largest prime number less than 100 is 97.	✓	
2 and 3 are the only consecutive prime numbers.	✓	
Total	**5**	**4**

(Circle the correct answer.)

Clue: The player who finds the kits is **male**/female.

visit twinkl.com

Clue 5: Shape

In each row, find the statement that is not correct.

The column with the most incorrect statements will tell you the age of the player who finds the kits.

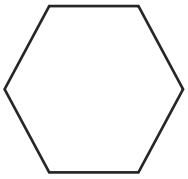	**Every angle in this shape is a right angle.**	This shape has six equal sides.	This shape has six lines of symmetry.
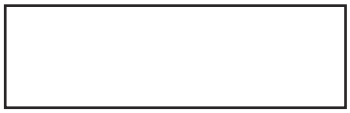	In this shape, opposite sides are equal.	This shape has four right angles.	**This is a regular shape.**
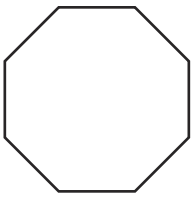	This is an octagon.	**All the sides in this shape are equal.**	This shape has four lines of symmetry.
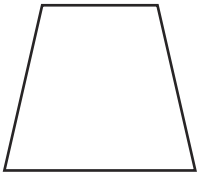	This is a trapezium.	This shape has one pair of parallel sides.	**This is a regular shape.**
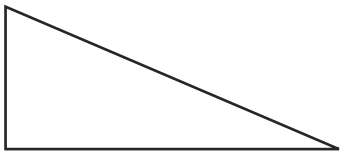	This shape has no lines of symmetry.	**All the sides in this shape are equal.**	This shape has one right angle.
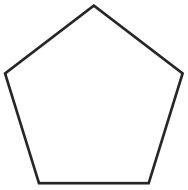	**This shape has no lines of symmetry.**	This shape has five equal sides.	Each angle in this shape is 108º.
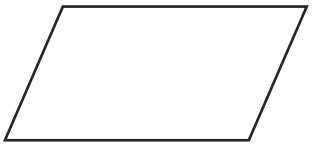	Opposite sides in this shape are parallel.	Opposite angles in this shape are equal.	**This shape has two lines of symmetry.**
	19-24	25-30	**31-35**

Clue: The player who finds the kits is aged **31-35**.

The player who is responsible for finding the missing kits is **Matt Martin**.

visit twinkl.com